* 3 2 5 1 *

C09–M–307/C09–MET–307

3251

BOARD DIPLOMA EXAMINATION, (C–09)
MARCH/APRIL—2018
DME—THIRD SEMESTER EXAMINATION

MACHINE DRAWING

Time : 3 hours] [*Total Marks* : 60

PART—A 5×4=20

Instructions : (1) Answer **all** questions.

(2) Each question carries **five** marks.

(3) All dimensions are in mm.

1. Draw two views of gib headed key. 3+2=5

2. Draw two views of double riveted zig-zag lap joint. 3+2=5

3. Draw the single-line symbols for the following pipe fittings : 5

(a) Plug

(b) 90° elbow

(c) Union

(d) Lateral

(e) Glove valve

WWW.MANARESULTS.CO.IN

4. Draw the following weld symbols : 1×5=5

(a) Single bevel-butt weld

(b) Single U-butt weld

(c) Single J-butt weld

(d) Slot weld

(e) Flat single V-butt weld

PART—B 40

Instructions : (1) Answer *any* **one** question.

(2) Priority should be given to the accuracy, neatness and dimensioning.

(3) Assume appropriate dimensions if not given in part drawings.

5.

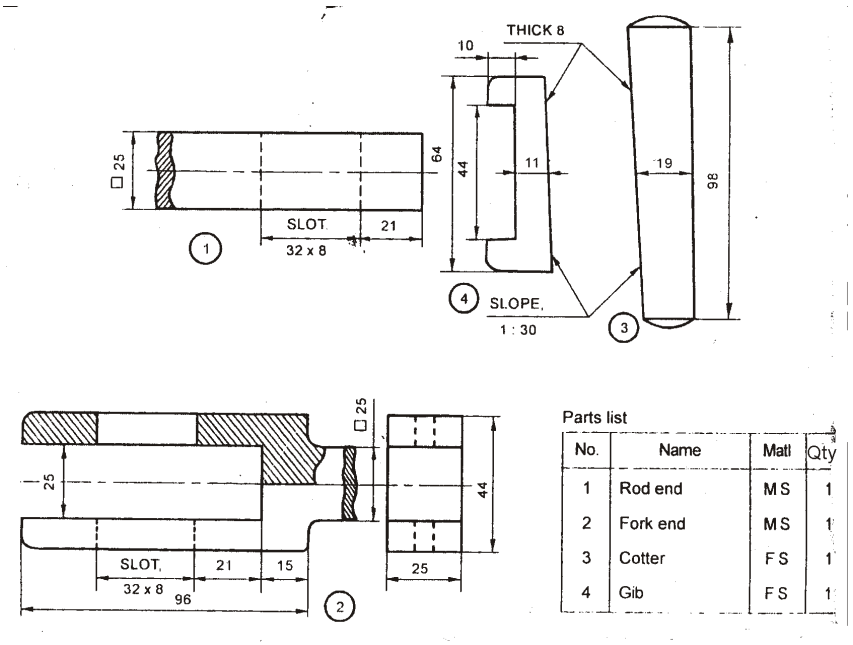

Study the given part drawings of cotter joint with gib. Assemble the parts and draw—

(a) half-sectional front view;

(b) left side view. 25+15=40

No.	Name	Matl	Qty
1	Rod end	MS	1
2	Fork end	MS	1
3	Cotter	FS	1
4	Gib	FS	1

Fig. 1 COTTER JOINT WITH A GIB

WWW.MANARESULTS.CO.IN

6.

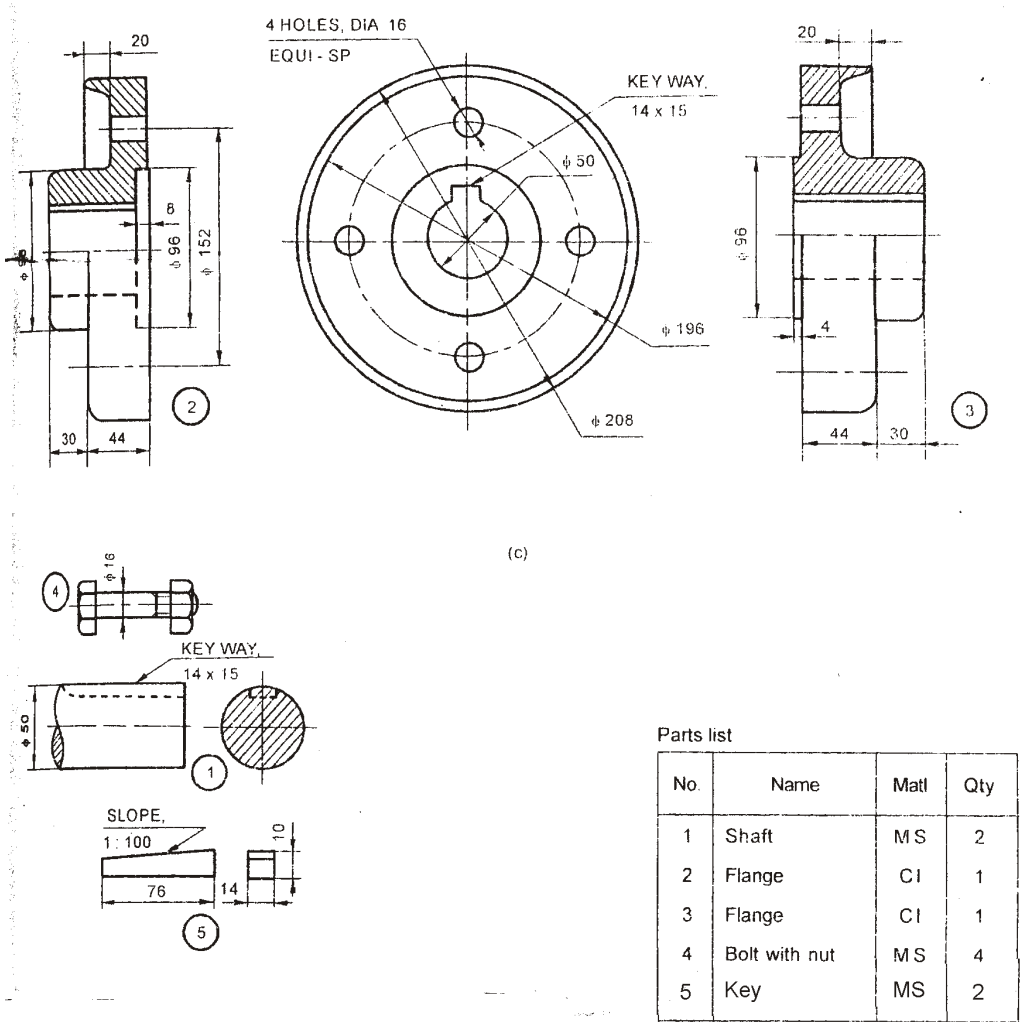

Study the parts of given protected flanged coupling. Assemble the parts and draw—

(a) half-sectional front view;

(b) left side view. 25+15=40

Parts list

No.	Name	Matl	Qty
1	Shaft	MS	2
2	Flange	CI	1
3	Flange	CI	1
4	Bolt with nut	MS	4
5	Key	MS	2

Fig.2 PROTECTED FLANGED COUPING

★ ★ ★

WWW.MANARESULTS.CO.IN